Week 8: Shoot for the Stars August 12-18

Look up at the night sky and into outer space and meet people who risked everything to follow their dreams.

Use the sheet below to mark off this week's activities as you complete them. See if you can get a BINGO!

Scan the QR code or visit www.michiganlearning.org/stars to see the playlist of videos for this week.

Stargaze	60 mins. of activity	Read for 20 minutes	Try the Cyberchase scavenger hunt	Watch Read, Write, ROAR!
Read for 20 minutes	Watch Math Mights	Watch the sunset	Draw an alien planet	60 mins. of activity
60 mins. of activity	Try Jamming on the Job's Match It	HAVE FUN! (Free Space)	Look at the clouds	Read for 20 minutes
Watch Read, Write, ROAR!	Draw a space creature	Watch Math Mights	Watch InPACT at Home	Visit a new place
Watch InPACT at Home	Read for 20 minutes	Stargaze	60 mins. of activity	Make flashlight constella-tions

Episode 2, Christina and Andrés meet Leslie, a Prescribed Fire Manager

Match It!

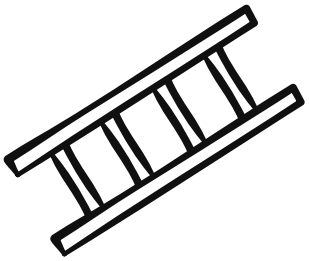

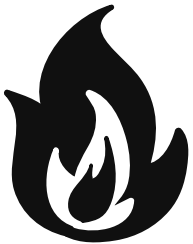

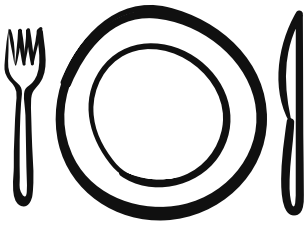

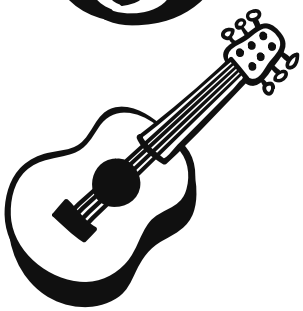

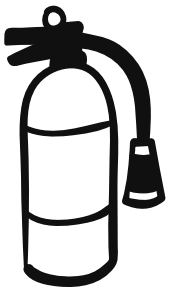

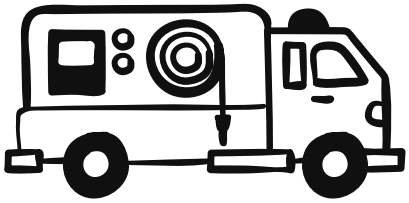

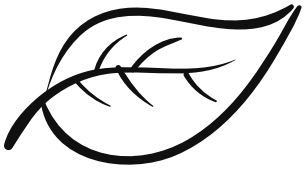

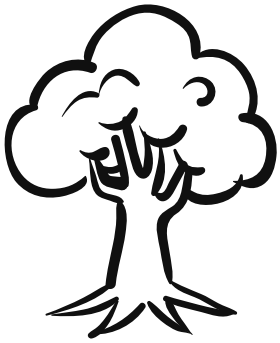

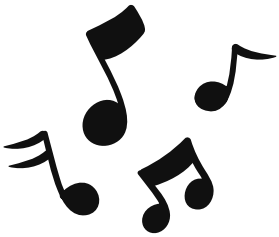

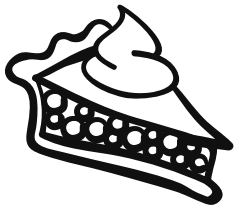

While you listen, help Christina and Andrés find the items that go together. Draw a line from an item on the left side to an item that matches it on the right.

Original Production Funding for Jamming on the Job is provided by a Ready To Learn Grant from the U.S. Department of Education through the Corporation for Public Broadcasting.

The contents of this podcast were developed under a grant from the Department of Education. However, those contents do not necessarily represent the policy of the Department of Education, and you should not assume endorsement by the Federal Government. The project was funded by a Ready To Learn grant [PR/Award No. S295A200004, CFDA No. 84.295A] provided by the Department of Education to the Corporation for Public Broadcasting.

PRODUCED BY: PBS NORTH CAROLINA

FUNDED BY: cpb

DESIGNED BY: curious media

Copyright © PBS North Carolina. All rights reserved.

SCAVENGER HUNT

In celebration of 20 years of *Cyberchase*, go on a scavenger hunt to find these 20 different things. To keep track of all the items you find, cross out each box as you go.

FIND

1. Something **green** 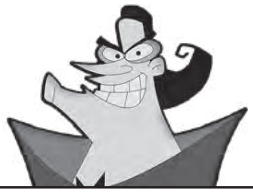	2. Something **round** 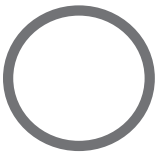	3. Something that makes **noise** 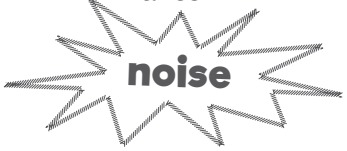	4. Something you **love** 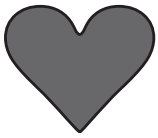
5. Something you can use to **measure** 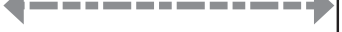	6. Something with a **number** on it 0 1 2 3 4 5 6 7 8 9	7. Something that keeps you **warm** 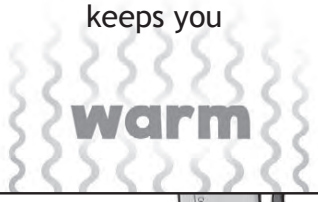	8. Something that goes on your **head** 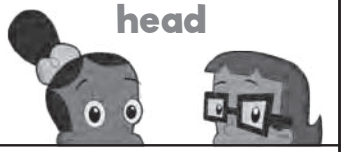
9. Something that's **taller** than you 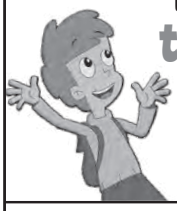	10. Something **SOFT** 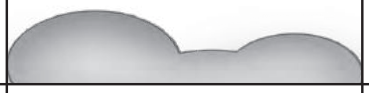	11. Something that comes in a **pair** 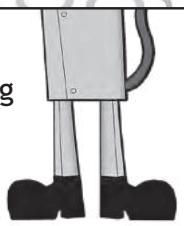	12. Something with **wheels** 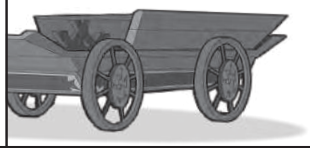
13. Something that **starts with "D"** 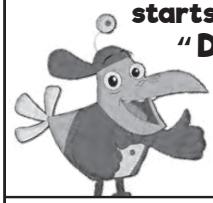 **Digit**	14. Something you can use to play **sports** 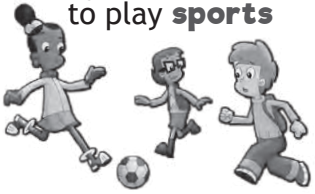	15. Something that **lights up** 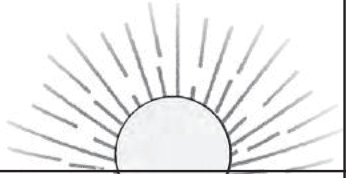	16. Something that can **open** and **close** 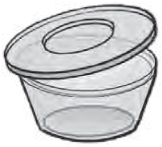
17. Something with **buttons** 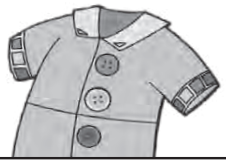	18. Something that can **bounce** 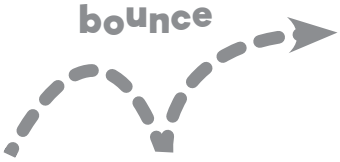	19. Something shaped like a **triangle** 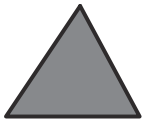	20. The number 20! 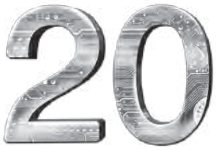

Watch CYBERCHASE on PBS KIDS
Check local listings or visit pbskids.org/cyberchase

CYBERCHASE is a production of THIRTEEN Productions LLC for The WNET Group. © THIRTEEN Productions LLC. All rights reserved. The PBS KIDS logo is a registered mark of PBS. Used with permission.

Flashlight Constellations

A constellation is a series of stars that form a picture in the sky. Astronomers use it today to help pinpoint the locations of other stars. Ask an adult to help cut out the four constellations and punch small holes on each star. These points are the locations of the stars in each constellation.

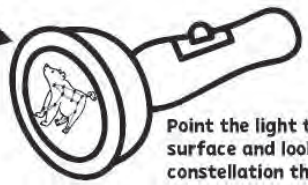

Choose the size circle that fits on your flashlight lens, cutting along the inner or outer dashed circle. Flip the picture so it's facing the flashlight.

Point the light to a dark surface and look at the constellation that shines through. One at a time, identify each constellation and talk about how you identified them.

URSA MAJOR

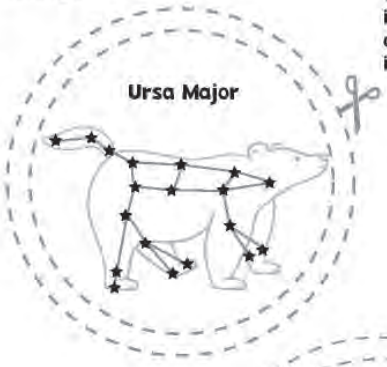

Ursa Major is also known as The Great Bear. Ancient Greeks tell the story about a beautiful girl named Callisto who was turned into a bear by a mean goddess. A tracker tried to catch the bear, but the Greek God Zeus saved Callisto by placing her up in the night sky where she was safe.

URSA MINOR

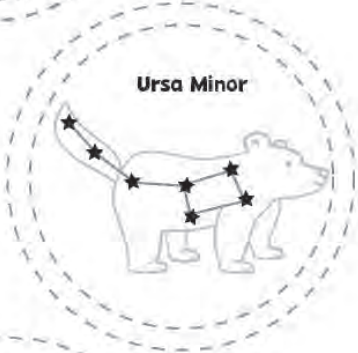

The story of Ursa Minor, or The Little Bear, comes from the Ancient Greeks. Arcas was a great hunter. One day while hunting in the woods, he came across a great bear. Little did he know that was actually his mother, Callisto, who was under a spell. Arcas was about to catch the great bear, but the Greek god Zeus, stopped him just in time and turned Arcas into a little bear so he could be with his mom. Zeus placed the two bears into the sky to keep them safe and protected.

LEO THE LION

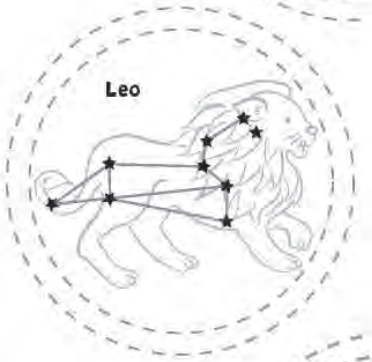

In Greek myths, Leo the Lion lived outside an ancient city called Nemea. For many years, Leo would scoop up people from Nemea and no one would stop him. One day, Hercules went to stop the lion and won. Everyone who the lion had caught was set free. Zeus made Leo a constellation in the night sky to remind people of the story of Hercules and Leo.

TAURUS THE BULL

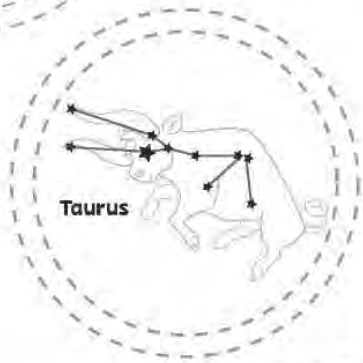

The Ancient Greeks tell the story of a wild bull named Taurus who had a bad temper. One day he trampled a field of wild flowers and Persephone, the Goddess of Spring, got very sad. Taurus apologized and they soon became good friends. From then on, every spring, Persephone would ride on Taurus' back and the two of them would make the flowers bloom as they walked by.

WIND DANCER FILMS

Find more games and activities at pbskidsforparents.org

Sponsored by: ABCmouse.com

The contents of this document were developed under a cooperative agreement (PR/Award No. U295A150003, CFDA No. 84.295A) from the U.S. Department of Education. However, these contents do not necessarily represent the policy of the Department of Education, and you should not assume endorsement by the Federal Government. © 2021 Jet Propulsion, LLC. Ready Jet Go! and the Ready Jet Go! logo are registered trademarks of Jet Propulsion, LLC. The PBS KIDS logo and PBS KIDS ® PBS. Used with permission. Corporate Funding is provided by ABCmouse.com. Made available by the Corporation for Public Broadcasting, a private corporation funded by the American people.

This page was left blank to cut out the activity on the other side.

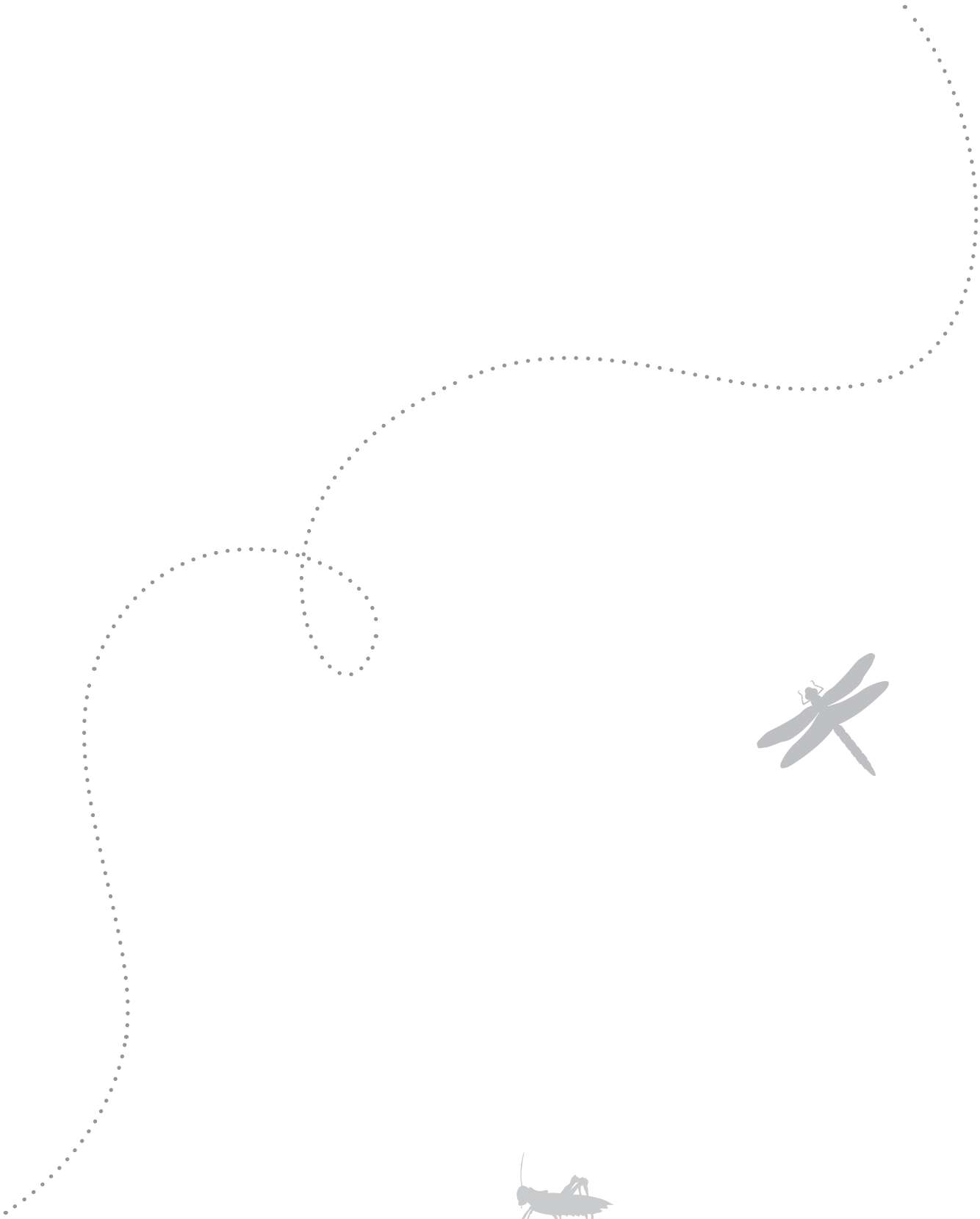

Flashlight Constellations

Constellation Key

URSA MAJOR

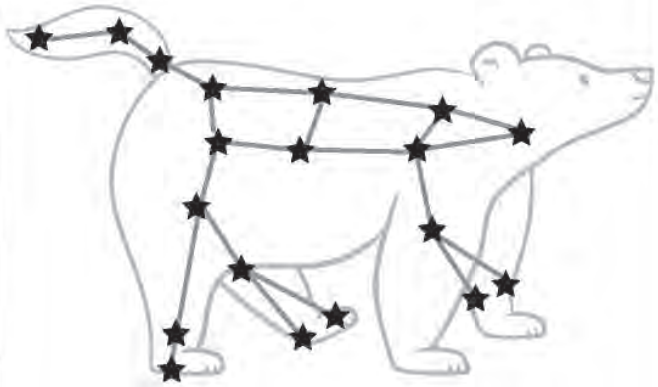

The Great Bear

URSA MINOR

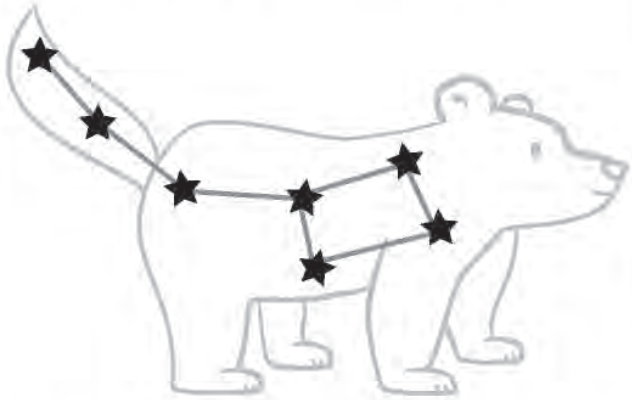

The Little Bear

LEO

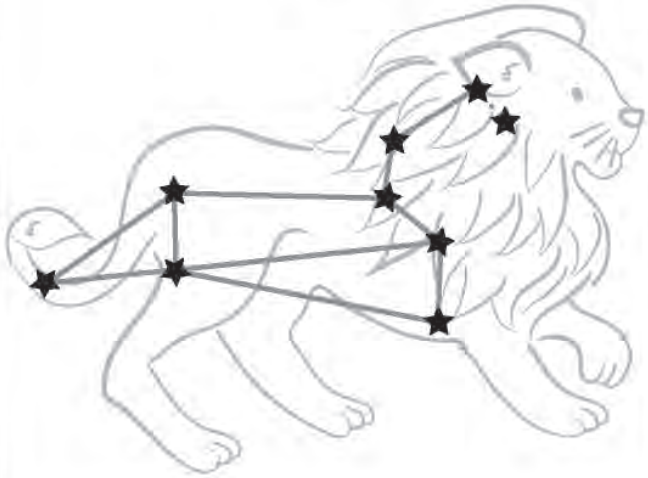

The Lion

TAURUS

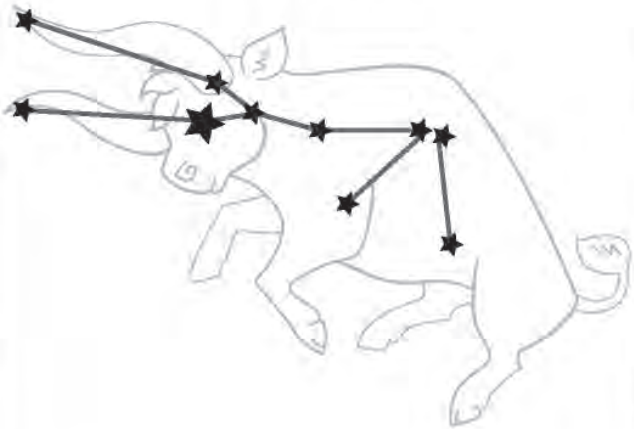

The Bull

WIND DANCER FILMS

Find more games and activities at **pbskidsforparents.org**

Sponsored by: ABCmouse.com

The contents of this document were developed under a cooperative agreement (PR/Award No. U295A150003, CFDA No. 84.295A) from the U.S. Department of Education. However, these contents do not necessarily represent the policy of the Department of Education, and you should not assume endorsement by the Federal Government. © 2021 Jet Propulsion, LLC. Ready Jet Go! and the Ready Jet Go! logo are registered trademarks of Jet Propulsion, LLC. The PBS KIDS logo and PBS KIDS ® PBS. Used with permission. Corporate Funding is provided by ABCmouse.com. Made available by the Corporation for Public Broadcasting, a private corporation funded by the American people.

ACTIVITY GUIDE

Episode 216: Our Round, Round World and Plurals
Book: *It's a Round, Round World* by Ellie Peterson

Scan below to watch lesson

Mystery Word

A **noun** identifies a person place, thing or idea.
A **singular** noun names one person place, thing or idea, while a **plural** noun names more than one person, place, thing or idea.

Most singular nouns need an **'s**' at the end to become **plural**.
For example,
Singular (1): dog
Plural (more than 1): dog**s**

Regular singular nouns ending in 's', 'ss', 'sh', 'ch', 'x', or 'z' need an '**es**' at the end to become plural.
For example,
Singular (1): glass
Plural (more than 1): glass**es**

Try It

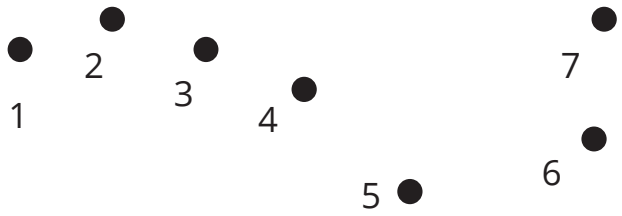

A **constellation** is a group of stars that forms a shape or picture. Connect the dots to see the Big Dipper Constellation shape.

Try It

-s or -es?
Practice making the following nouns plural by adding -s or -es. Remember to look at the ending to decide.
*Words ending with 's', 'ss', 'sh', 'ch', 'x', or 'z' need an '**es**'*

brush___	can__
tent____	bus__
hand___	mess__
pen___	lunch__
box___	pin__

Try It

Observation means to notice or see, or watch or listen carefully.
Find somewhere where you can use your senses to make some observations. Write what you hear, see, smell, or feel.

_____

_____

_____

_____

_____

Michigan Learning Channel

Read, Write, ROAR!™ 1st Grade Episode 216

ACTIVITY GUIDE

Episode 215: Protecting Our Planet

Scan below to watch lesson

Read It

Read the following passage out loud. Underline the compound words.

Yesterday, in art class, we were making posters out of cardboard. We used markers, magazines, and watercolor paints. Our posters were all about reducing, reusing, and recycling. We brainstormed ideas on the whiteboard and on notebook paper. When we finished, we posted our classwork in the hallways, the lunchroom, and on the playground.

Words to Know

Compound Word - a word that is made up of two or more smaller words

Types of Compound Words:

A **simple compound word** has two syllables
sun + shine = sunshine

A **complex compound word** has *more* than two syllables.

after + noon = afternoon

Read It

Choose one compound word that you underlined above. Write each word that makes up the compound word on a blank below. Rewrite the word from the paragraph on the next line..

_____ + _____
word word

_____

Is this word a simple or complex compound word?

Try It

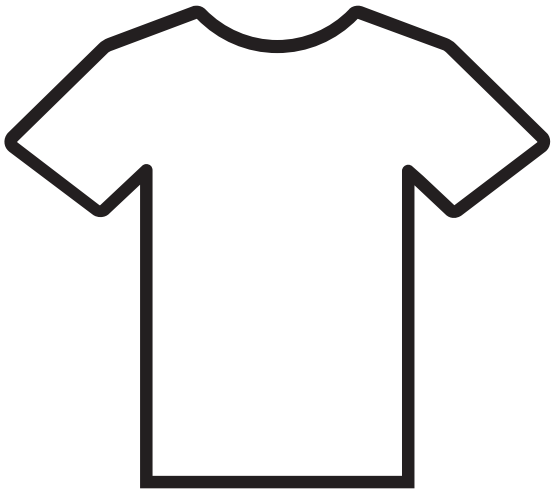

Design your own tee shirt to promote reducing, reusing, and recycling.

ACTIVITY GUIDE

Episode 215: Closed, Open, and V-C-E Part 3
Book: *Greta and the Giants* by Zoe Tucker

Scan below to watch lesson

Think About It

When you are reading a story, think about the way the characters act. What patterns and behaviors do they display?

A character's behaviors and patterns help us make predictions and infer the kind of person they are using our schema (background information).

Foundational Skills

Character theory is the name of the character + your thoughts about the character + evidence in the book that provides support for your thoughts.

Try It

Use the graphic organizer below to create a **character theory** about a character in a book that you are reading.

Who is the character?

How does the character act? (patterns and behaviors)

_____ **is** _____ **because**

_____.

_____ **is** _____ **because**

_____.

_____ **is** _____ **because**

_____.

Draw Triangles, Rectangles, and Squares

Draw a triangle.

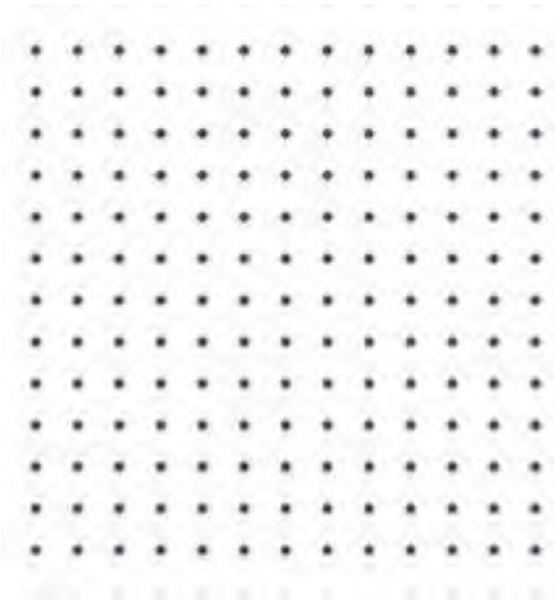

Draw a non-triangle.

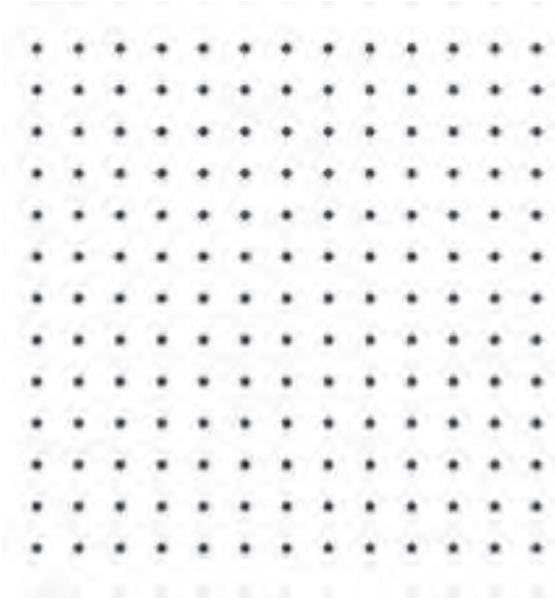

Draw a rectangle.

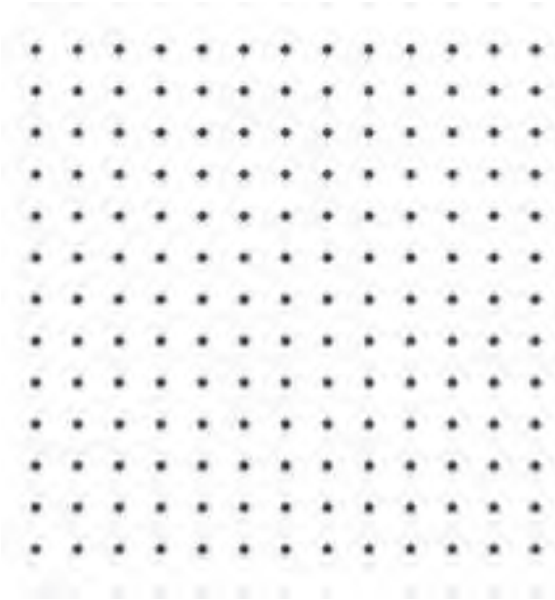

Draw a non-rectangle.

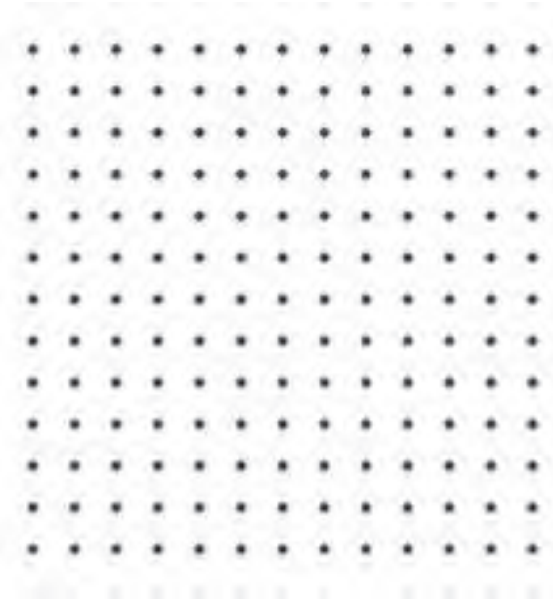

The Toy Store

Look at the prices of the toys, then answer the questions on the following page.

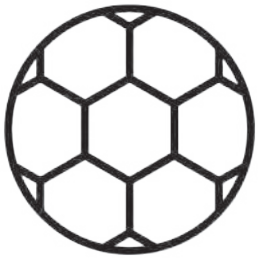

soccer ball
$1.00

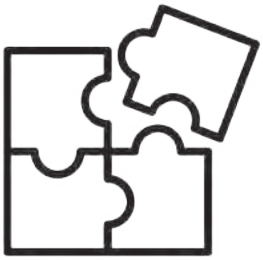

puzzle
15¢

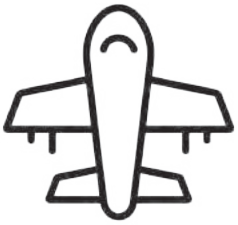

airplane
25¢

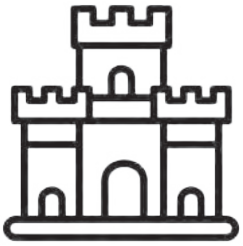

castle
99¢

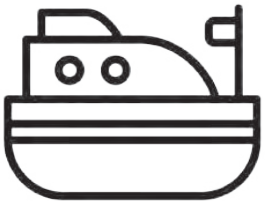

boat
20¢

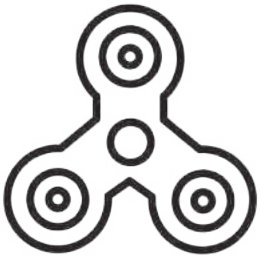

fidget spinner
30¢

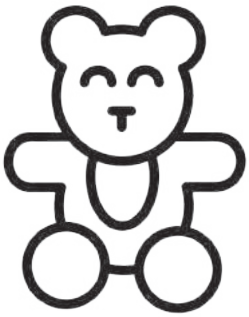

bear
39¢

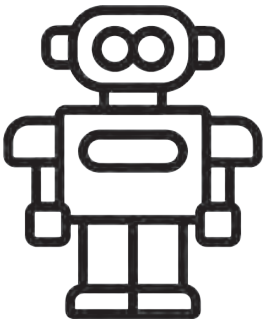

robot
75¢

Math Mights 2nd Grade #318 | © Strategic Intervention Solutions, LLC | mathmights.org

I bought three robots and a soccer ball. How much did I spend?

I bought two toys and spent 40¢. What might I have bought?

I bought a castle and a fidget spinner and gave the shopkeeper 6 quarters. How much change did I receive?

You buy a boat and four airplanes. How much do you spend?

Ben buys 2 robots and a puzzle. How much change will he get from a 5 dollar bill?

I buy one bear and two castles. How much do I spend?

Choose any one item from the store. Show what coins you could use to pay the exact cost.

Choose any two items from the store. Show what coins you could use to pay the exact cost.

You buy five puzzles. How much change do you get from a one dollar bill?

I spent $1.19 at The Toy Store. What might I have bought?

Interpret Data From a Line Plot

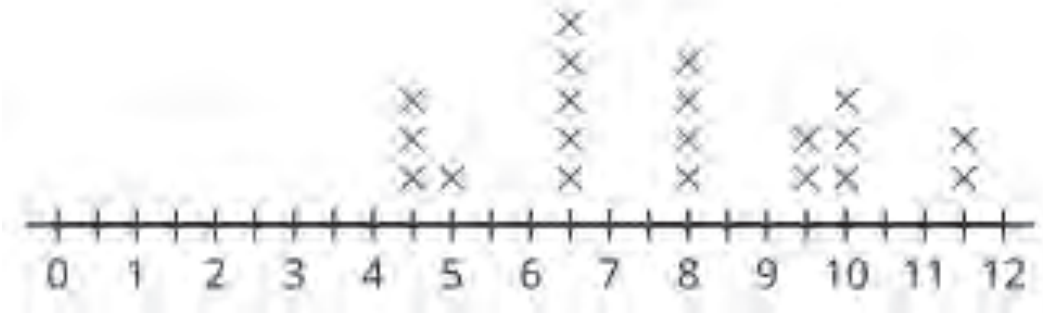

Directions: Select **ALL** of the statements that are true about the measurements in the line plot below.

length of paper airplanes (inches)

A. 5 paper airplanes had a length of $6\frac{1}{2}$ inches.

B. 6 paper airplanes had a length of $9\frac{1}{2}$ inches.

C. There were 12 paper airplanes measured.

D. There were 20 paper airplanes measured.

E. The shortest paper airplane was 5 inches.

F. The shortest paper airplane was $4\frac{1}{2}$ inches.

Math Mights 3rd Grade #403 | © Strategic Intervention Solutions, LLC | mathmights.org